SCHOOL OWLS
Practice and Learn

Name:_____ Date:_____

Cube Train

Use 2 Colors to make the different combinations of block which adds upto 5 and write the number sentence :

1)	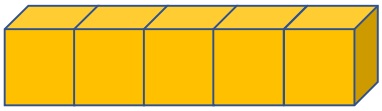	☐ + ☐ = 5
2)	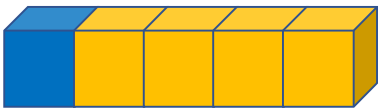	☐ ☐ ☐
3)	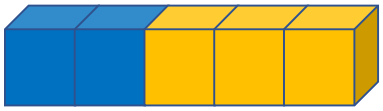	☐ ☐ ☐
4)	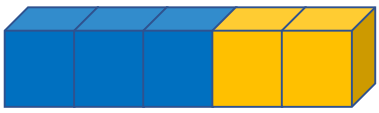	☐ ☐ ☐
5)	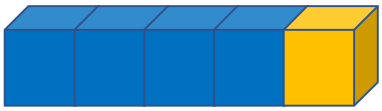	☐ ☐ ☐
6)	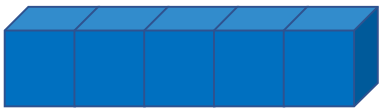	☐ ☐ ☐

Correct:_____ Incorrect:_____